MADRASAH WAK TANJONG AL-ISLAMIAH

PRIMARY 1 INTAKE TEST

MATHEMATICS

SAMPLE PAPER

1) Count and write the number of items in the box.(3 marks)

(a) 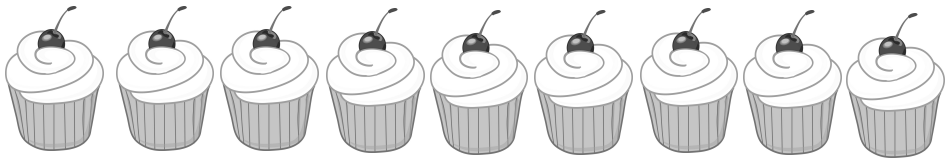

(b) 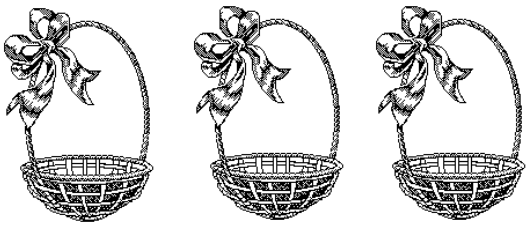

(c) 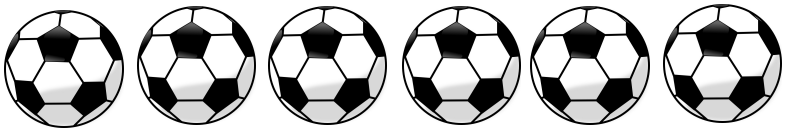

2)

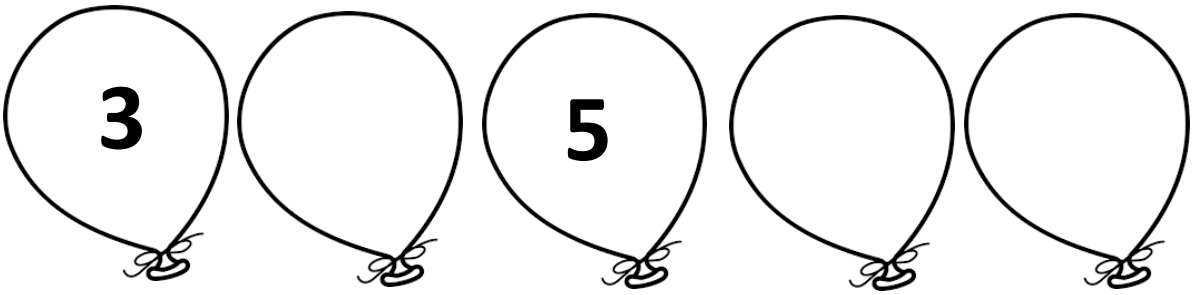

Complete the number pattern below. (3 marks)

3) Tick ✓ the set that has <u>more</u>. (1 mark)

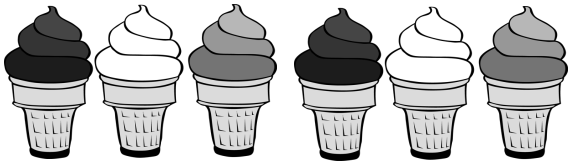	
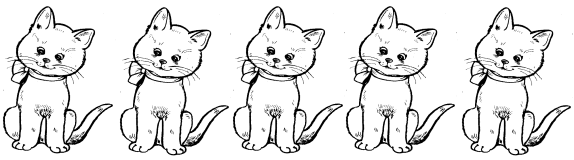	

4) Tick ✓ the set that has <u>fewer</u>. (1 mark)

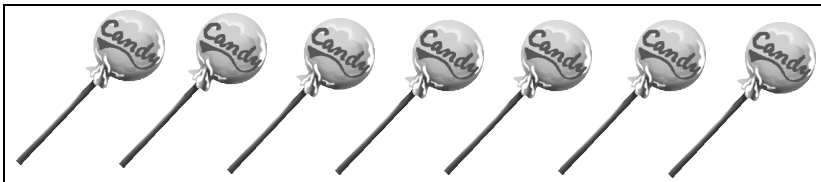	
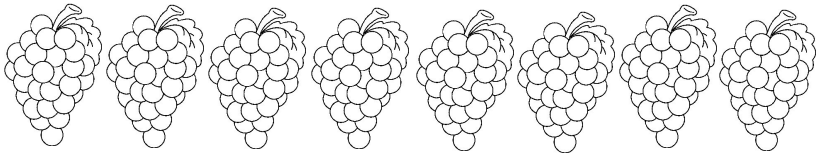	

5)

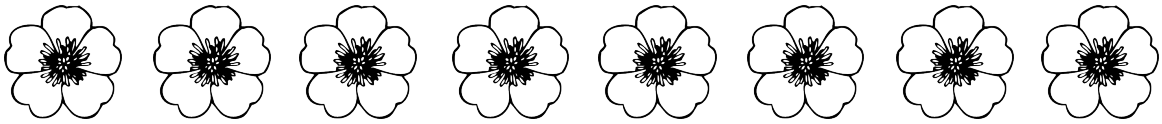

Circle the 5th flower. (1 mark)

1st

6)

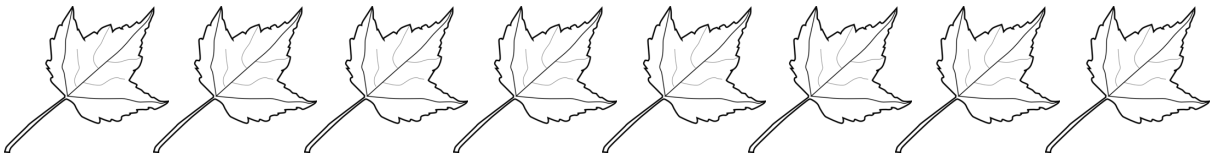

Circle the 3rd leaf. (1 mark)

1st

7) Draw the shape that comes next in each pattern.(2 marks)

(a) 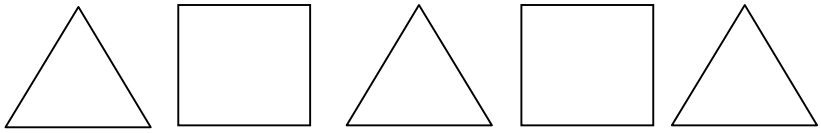 _____

(b) 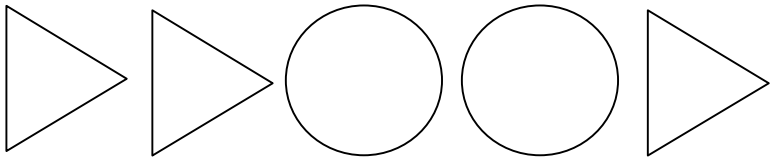 _____

8) Do these sums. (8 marks)

(a)

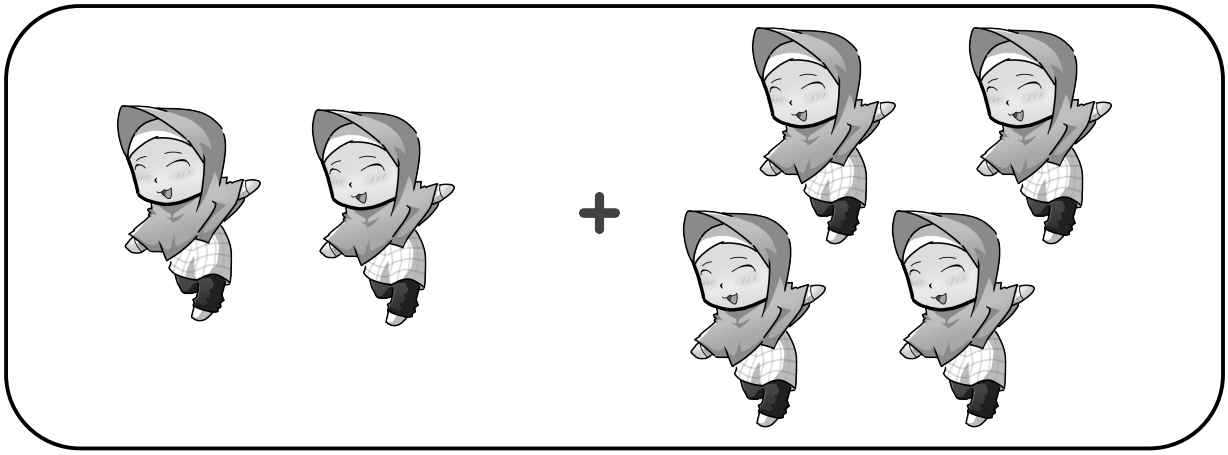

2	+	4	=	

(b)

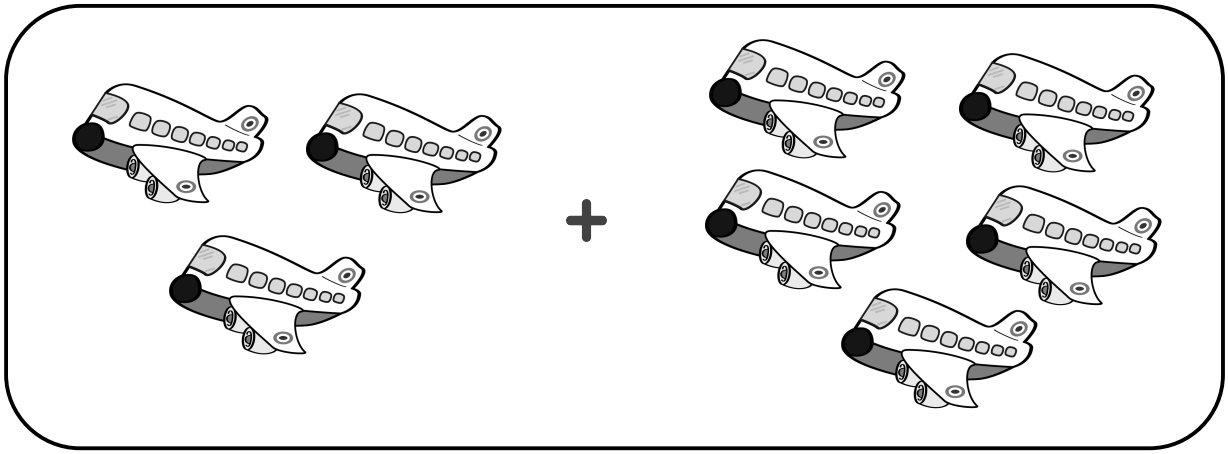

	+		=	

(c)

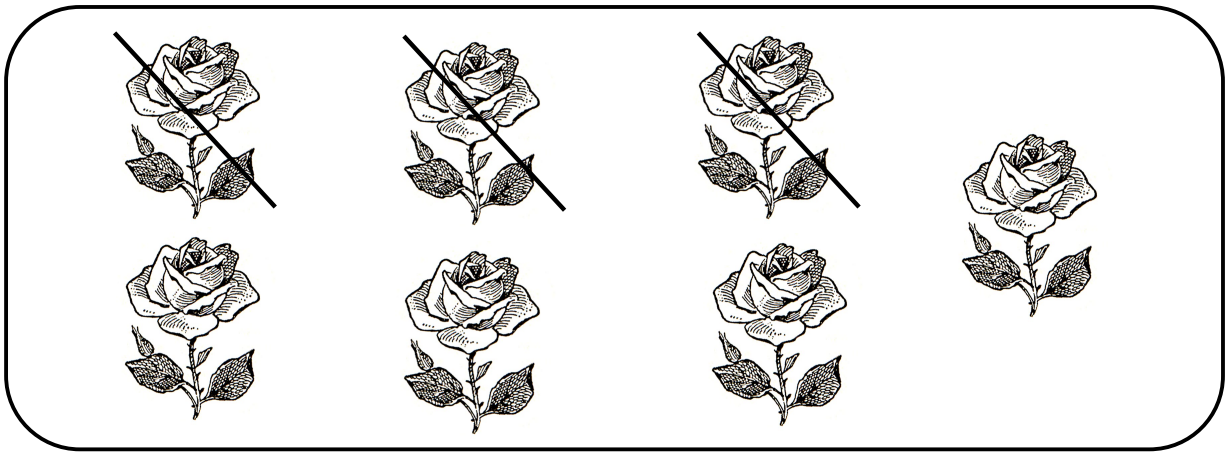

7	−	3	=	

(d)

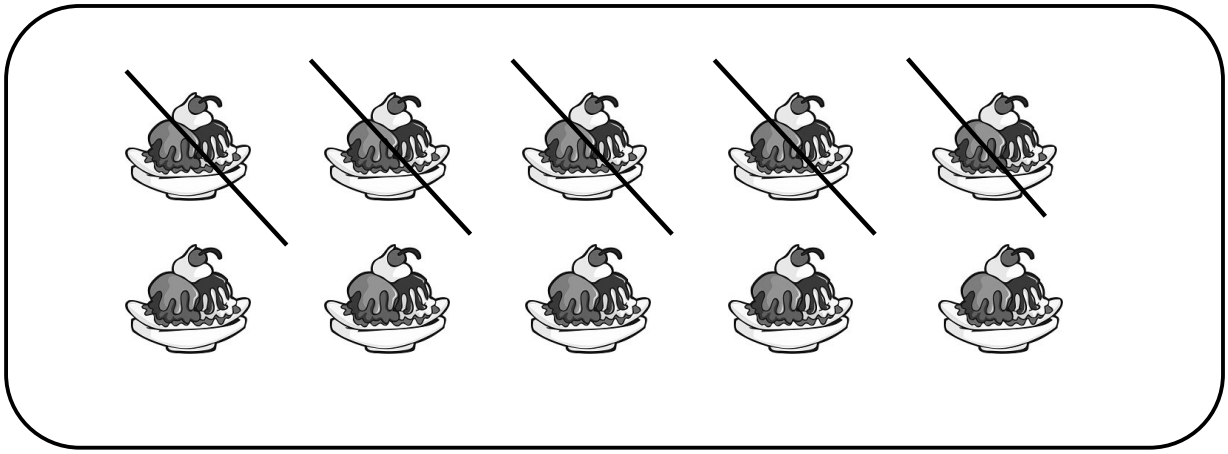

	−		=	

9) Do this sum. (5 marks)

(a)

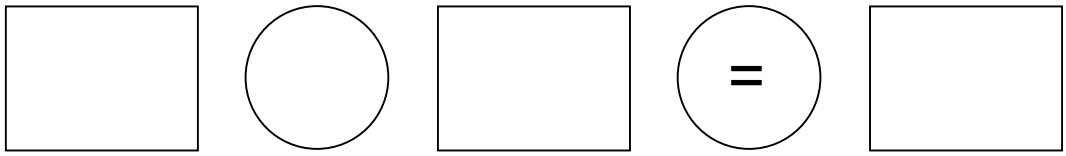

Ali has 6 pens.

Tom has 5 pens.

How many pens do they have altogether?

They have _____ pens altogether.